16-3
Practice

Answer these questions on a separate sheet of paper.

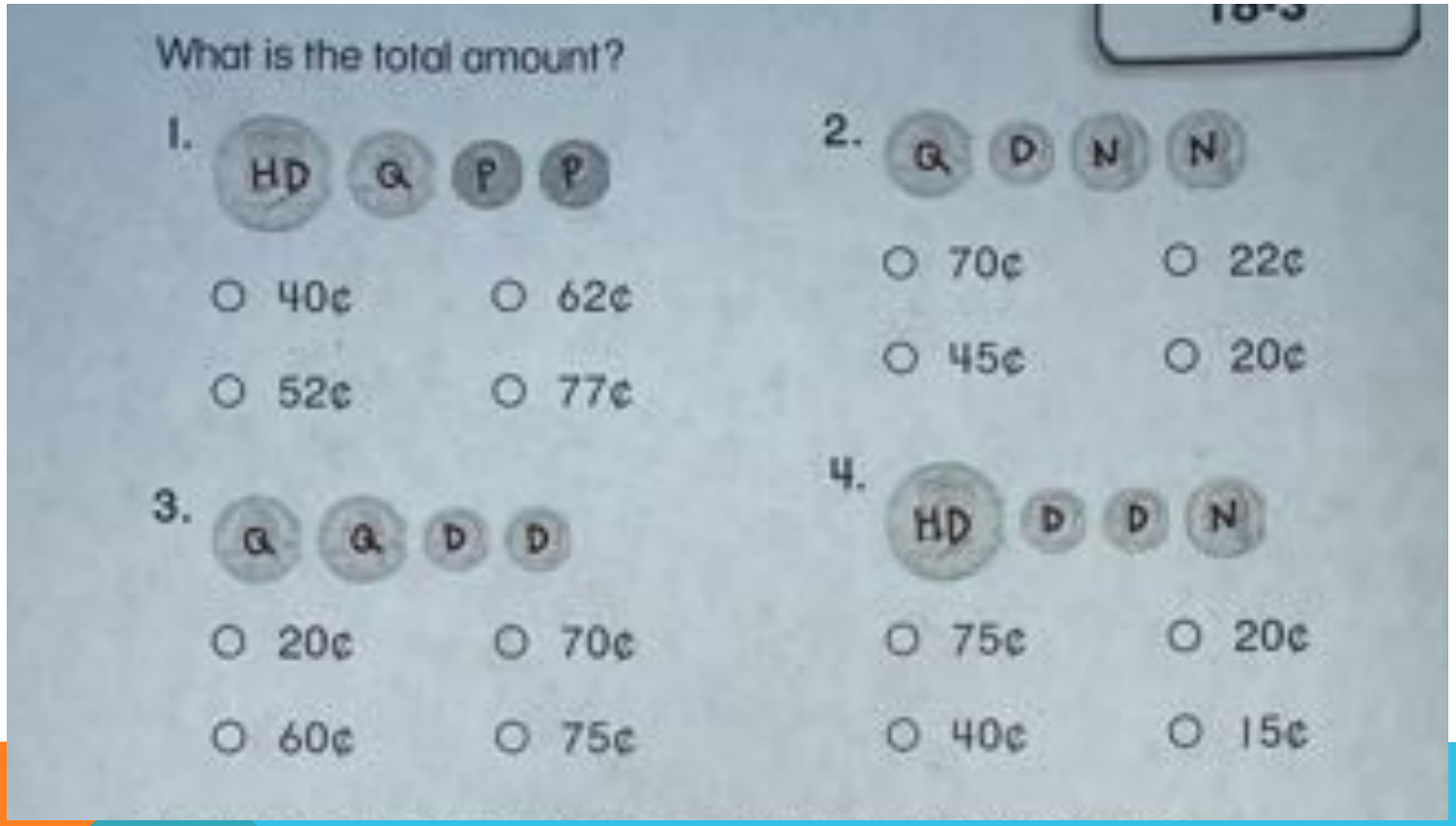

What is the total amount?

1. HD Q P P

○ 40¢ ○ 62¢

○ 52¢ ○ 77¢

2. Q D N N

○ 70¢ ○ 22¢

○ 45¢ ○ 20¢

3. Q Q D D

○ 20¢ ○ 70¢

○ 60¢ ○ 75¢

4. HD D D N

○ 75¢ ○ 20¢

○ 40¢ ○ 15¢

Counting Collections of Coins

Draw the coins from the greatest to the least value.
Count on to find the total amount. You can use coins.

1. 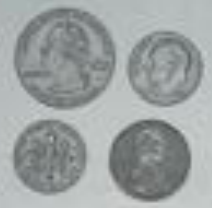

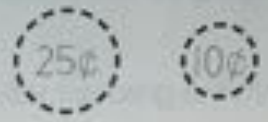

25¢ 35¢ ____ ____

The total amount is 46¢.

2. 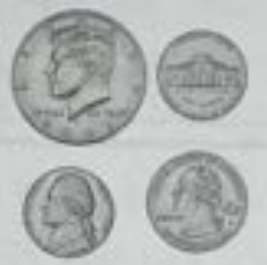

____ ____ ____ ____

The total amount is ____.

3.

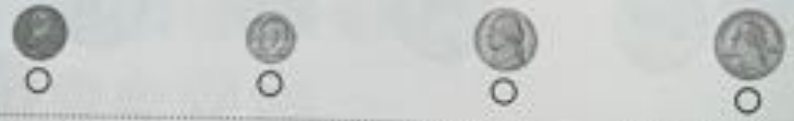

Karen has 85 cents. She has a half dollar and a dime. Which other coin does Karen have?

4.

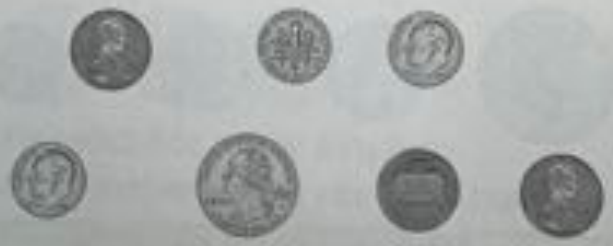

Estimation Kobe has about 50¢. Circle the coins he might have.

Coin Sense

Reasoning

Find the coins needed to buy the toy.
Write how many coins to use.

1. 67¢					2
2. 82¢					
3. 46¢					
4. 57¢					