16-3 Counting Collections of Coins

Watch video lesson on Class Dojo. Then answer these questions on a separate sheet of paper.

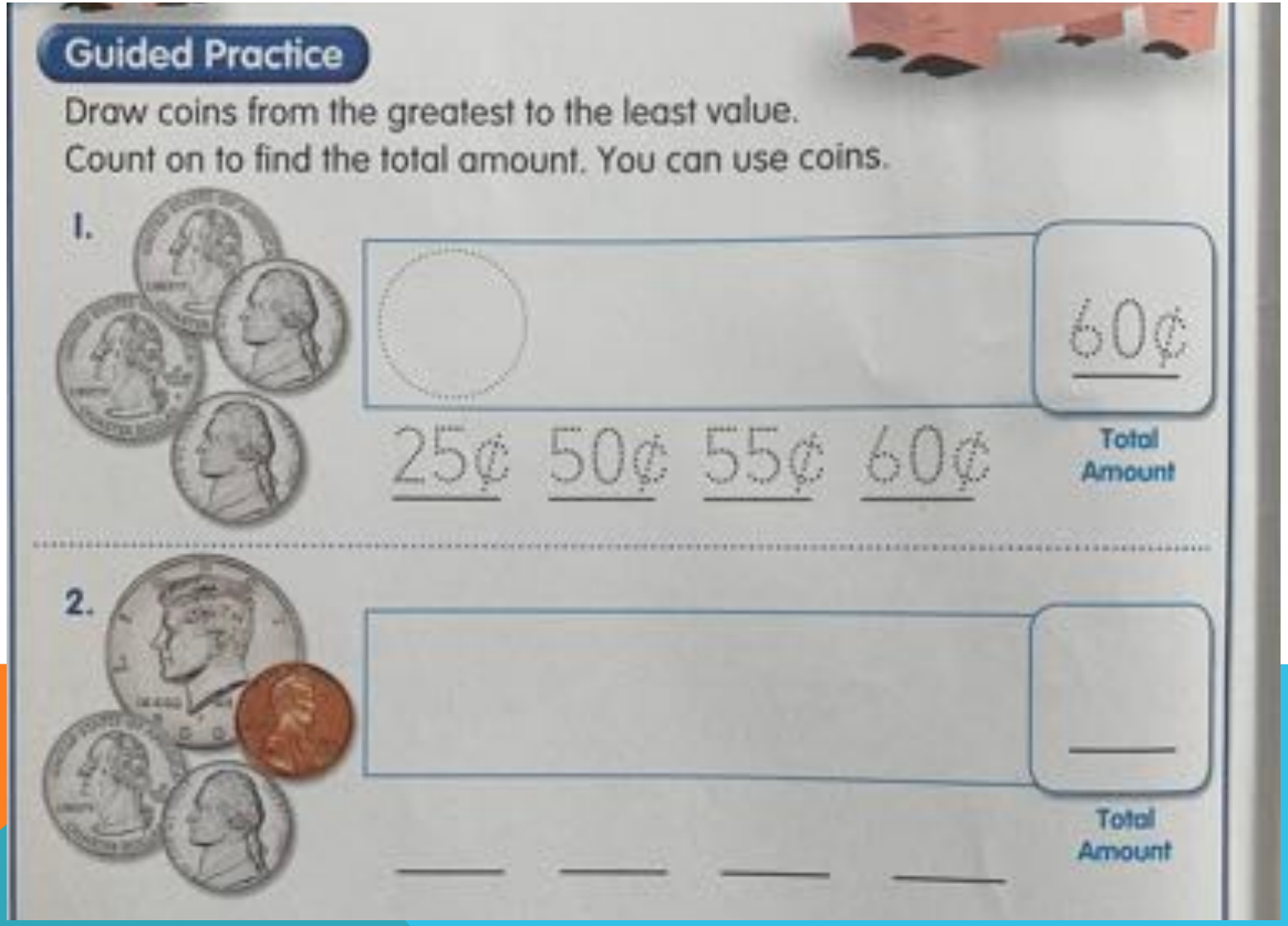

Guided Practice

Draw coins from the greatest to the least value.
Count on to find the total amount. You can use coins.

1.

60¢

Total Amount

25¢ 50¢ 55¢ 60¢

2.

Total Amount

Independent Practice

Word Bank
greatest value
least value

Count on to find the total amount.

3. 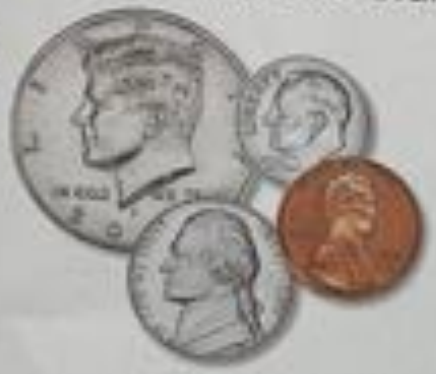

_____ _____ _____ _____

The total amount is _____ .

4. 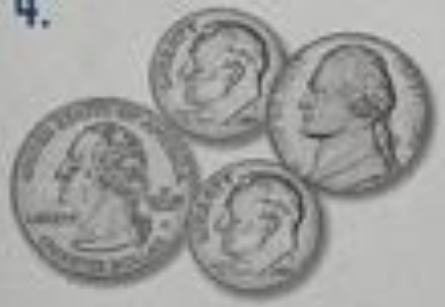

_____ _____ _____ _____

The total amount is _____ .

Reasoning What 4 coins have a value of 20¢?

5. Draw the coins.
Write the value of each coin.

Problem Solving

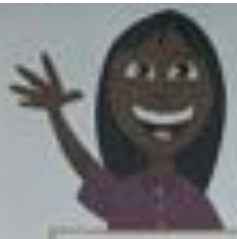

Draw a picture to solve.
You may use coins.

6. Alexa has 4 coins.
The total amount is 90¢.
Which coins does Alexa have?

Alexa has _____

_____.

7. Lydia has 3 coins.
The total amount is 40¢.
She has 1 quarter and 1 nickel.
Which shows her third coin?

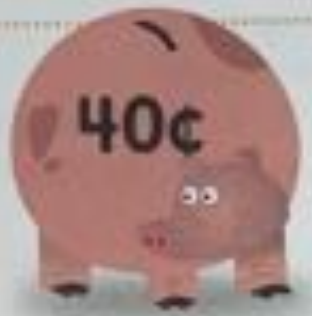

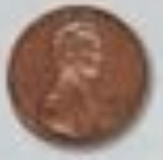

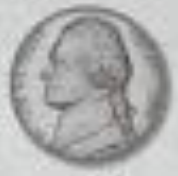

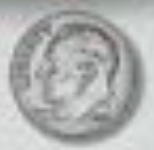

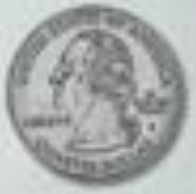

○ ○ ○ ○

FOLD

© Pearson Education, Inc.