# 16-2
# Quarter and Half-Dollar

Watch video lesson on Class Dojo. Then answer these questions on a separate sheet of paper.

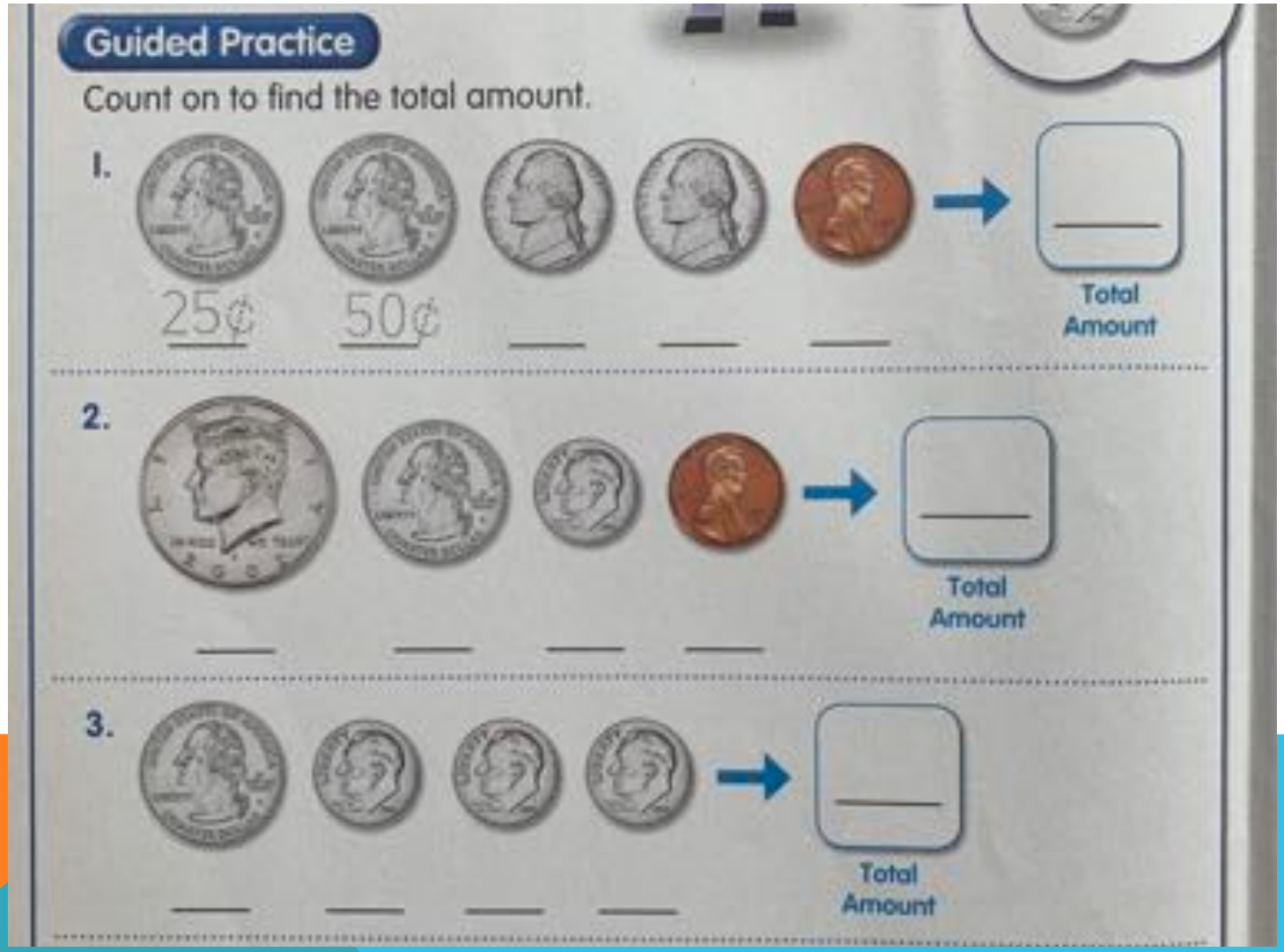

Guided Practice

Count on to find the total amount.

1. 25¢ 50¢ ___ ___ ___ → ___ Total Amount

2. ___ ___ ___ ___ → ___ Total Amount

3. ___ ___ ___ ___ → ___ Total Amount

## Independent Practice

Count on to find the total amount.

**Word Bank**
quarter
half-dollar

4.

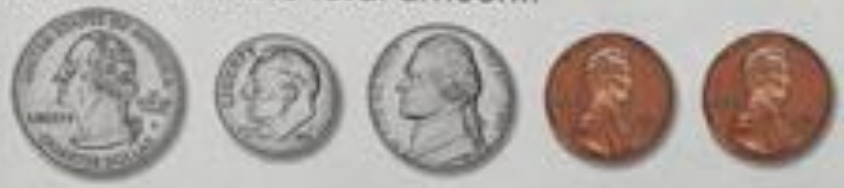

_____ _____ _____ _____ _____

Total Amount _____

5.

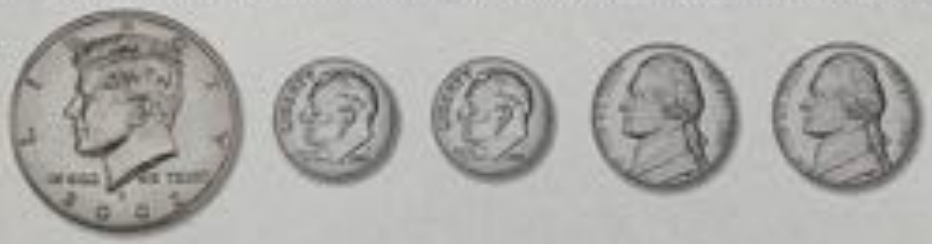

_____ _____ _____ _____ _____

Total Amount _____

**Number Sense** Draw the missing coin.

6.

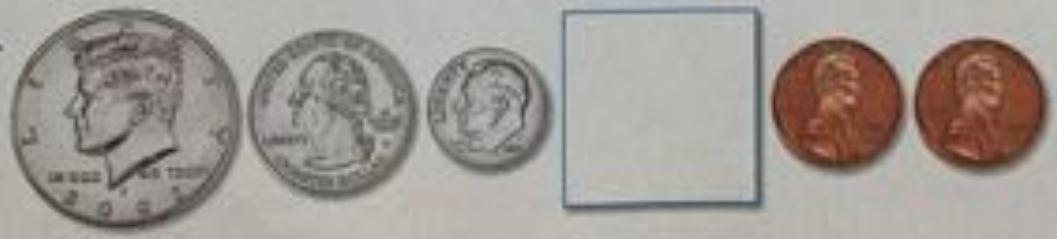

→ 92¢

## Problem Solving

Draw a picture to show your answer.

7. Tori has coins that total 65¢.
   She counts the value of the coins:
   25¢, 50¢, 60¢, 65¢.

   Which coins does Tori have?

8.

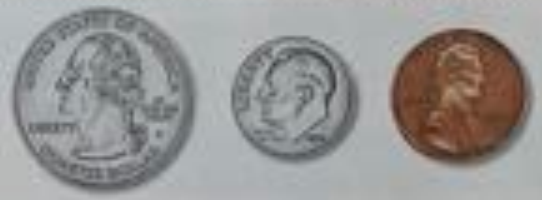

Lucas has the coins shown.
   Which item does he have
   exactly enough money to buy?

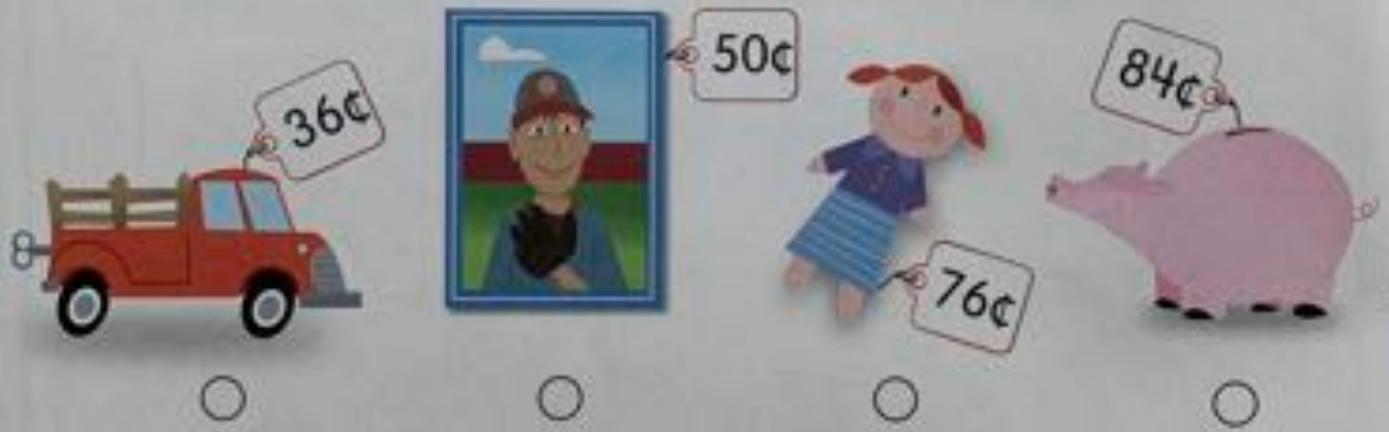


FOLD

© Pearson Education, Inc.